True or False?

Fruit	Number of Children
Orange	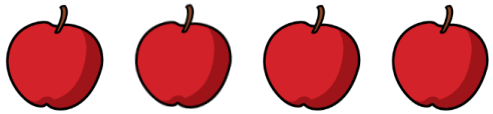
Banana	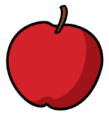
Grapes	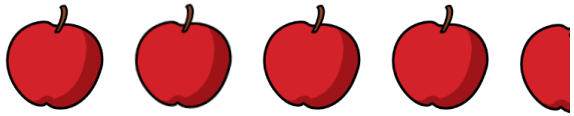

19 children were asked to choose their favourite fruit.

The difference between the number of children who chose orange and banana was 3

White Rose Maths

True or False?

False

Fruit	Number of Children
Orange	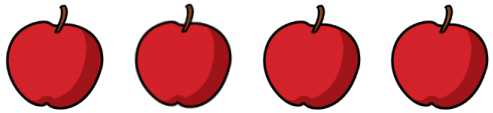
Banana	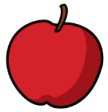
Grapes	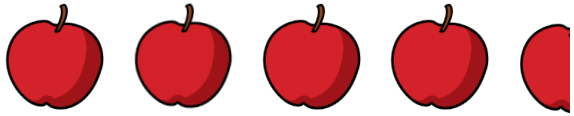

If 19 children were asked, each apple represents 2 children.

$$8 - 2 = 6$$

White Rose Maths