Lions Due in Monday 29th June 2020

MATHS HOMEWORK

Name: _____

Date: _____

1	89+ 10=
2	51+ 5=
3	35-6=
4	Find a half of 18.

Lions Due in Monday 29th June 2020

5	**List odd numbers between 30 and 40.**
6	**Double 5**
7	**60+ ☐ = 67**
8	**☐ = 43-3**