Lions Due in Monday 8th June 2020

MATHS HOMEWORK

Name: _____

Date: _____

1	67+ 10=
2	34+ 3=
3	29-6=
4	Find a half of 10.

Lions Due in Monday 8th June 2020

5 **List odd numbers between 20 and 30.**

6 **Double 7**

7 **60+ ☐ = 63**

8 **☐ = 67-5**