

# MATHS HOMEWORK

**1**  $47 + 10 =$

**2**  $63 + 5 =$

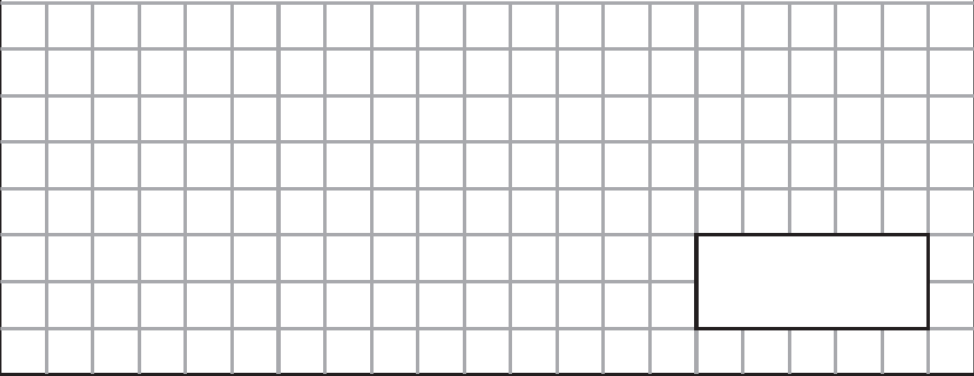
**3**  $19 - 8 =$

**4** Find half of 16.

Name: \_\_\_\_\_ Date: \_\_\_\_\_


# Lions Due in Monday 4th May 2020

**5** Share 20 into 4 groups.




A grid for problem 5 with a small empty box for the answer.

**6** Double 11




A grid for problem 6 with a small empty box for the answer.

**7**  $50 + \square = 53$



A grid for problem 7 with a small empty box for the answer.

**8**  $\square = 35 - 4$



A grid for problem 8 with a small empty box for the answer.